Maths Mastery

Year 4

Count Backwards Through Zero

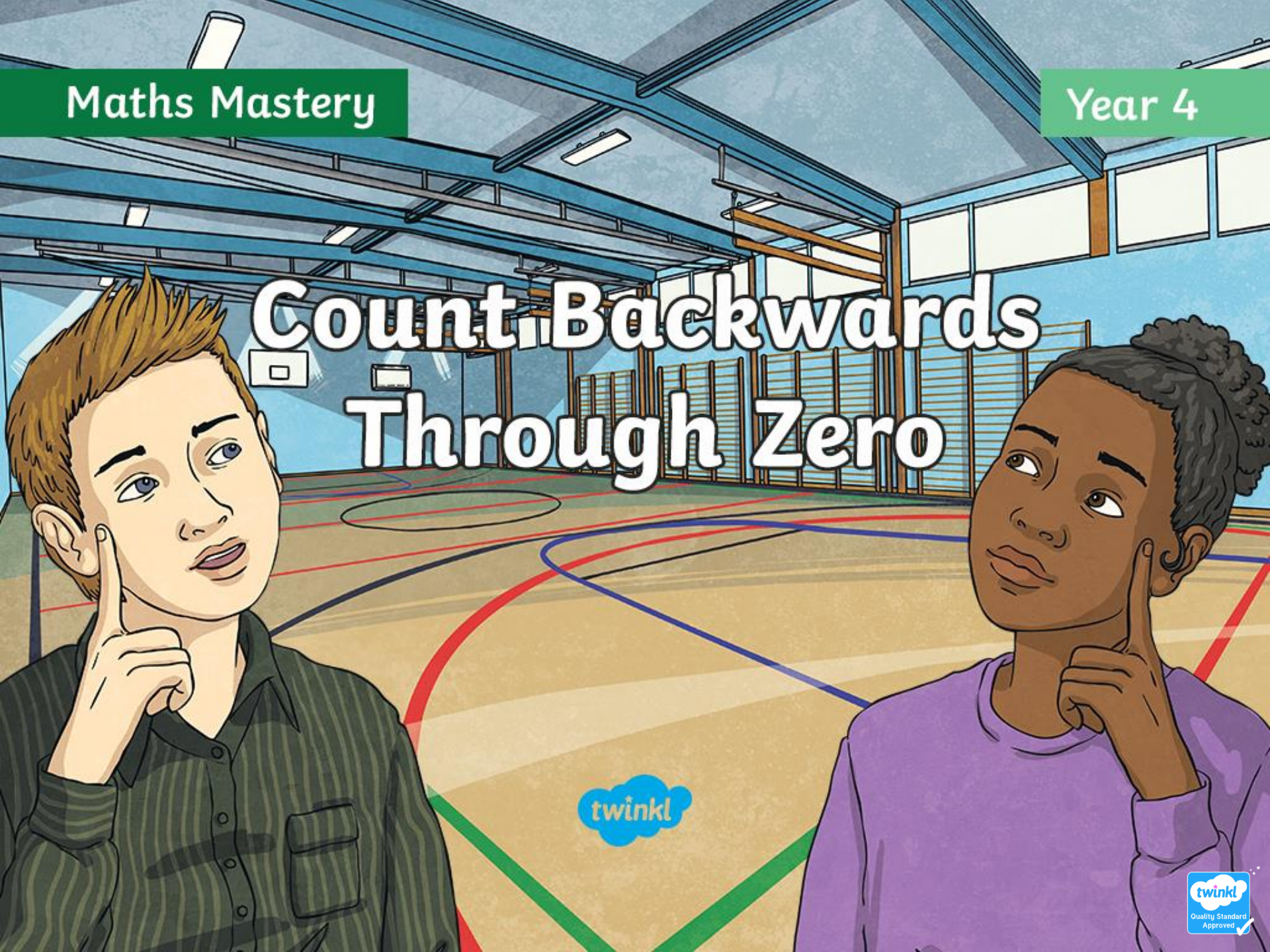

twinkl

twinkl Quality Standard Approved

Counting Backwards

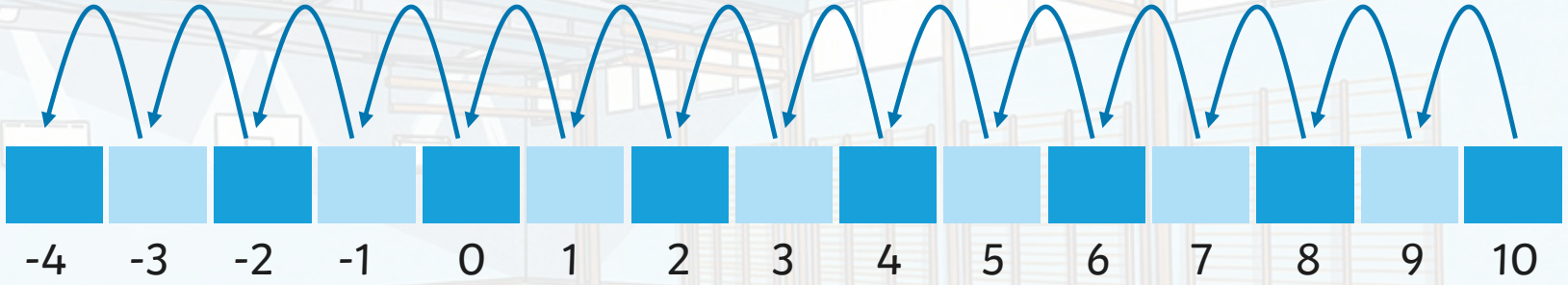

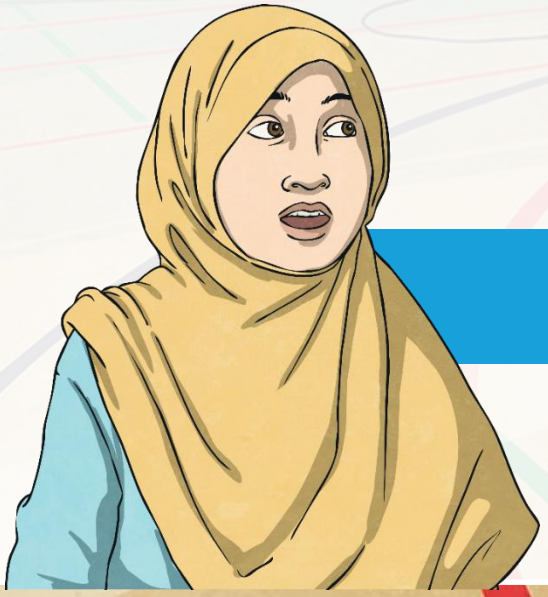

Fatima counts backwards from 10:

Continue counting.

twinkl.com

Number Line

Here is a number line with some numbers marked. Laura needs some help to complete the line.

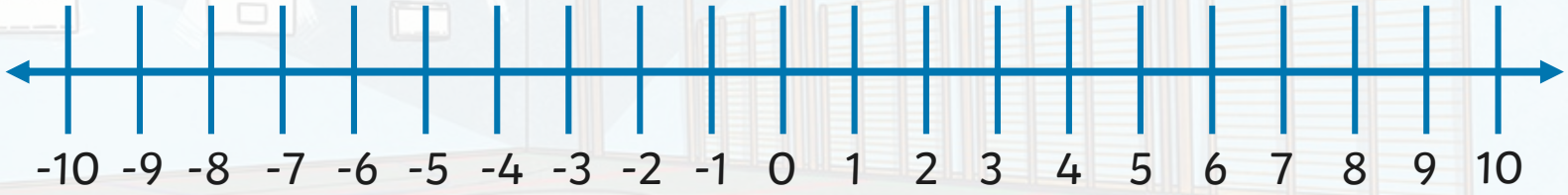

Check your answer with a partner.

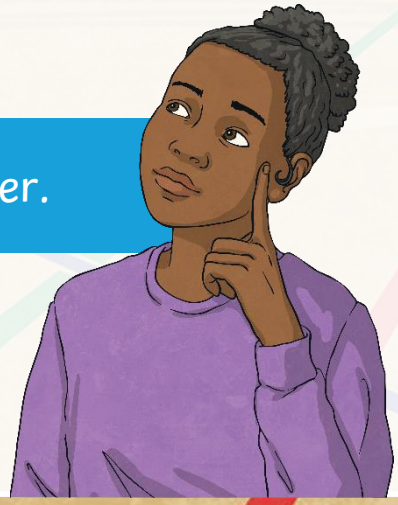

twinkl.com

Questions on a Number Line

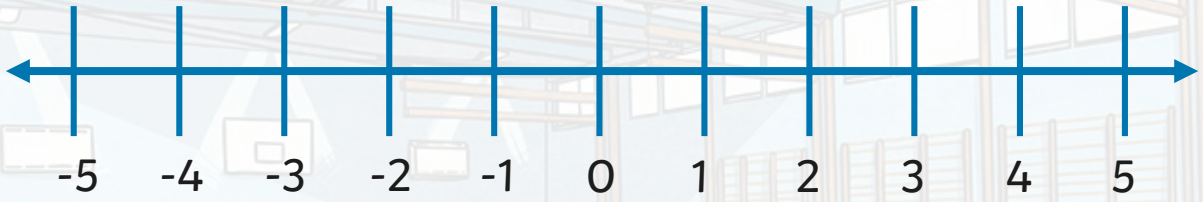

Alfie draws a number line and writes some questions:

1. What number is 7 less than 4?
2. Count 6 backwards from 2.
   What number do you get to?
3. What number is 5 less than 3?

-3, -4, -2

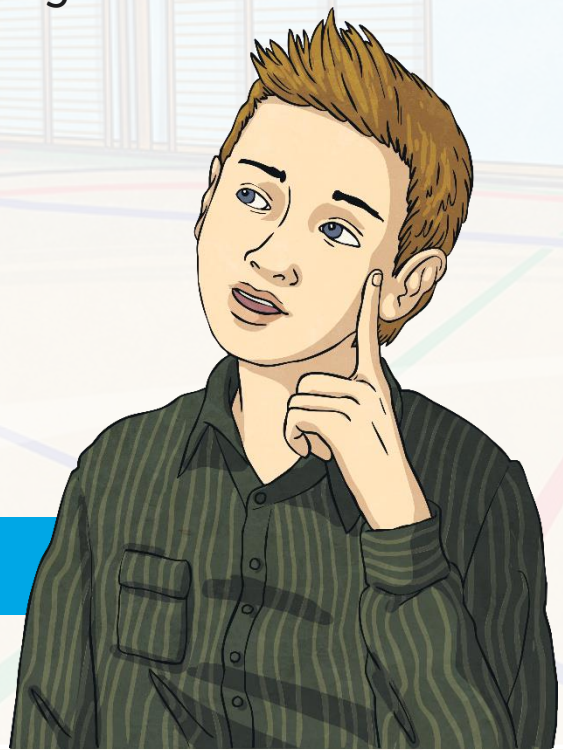

twinkl.com

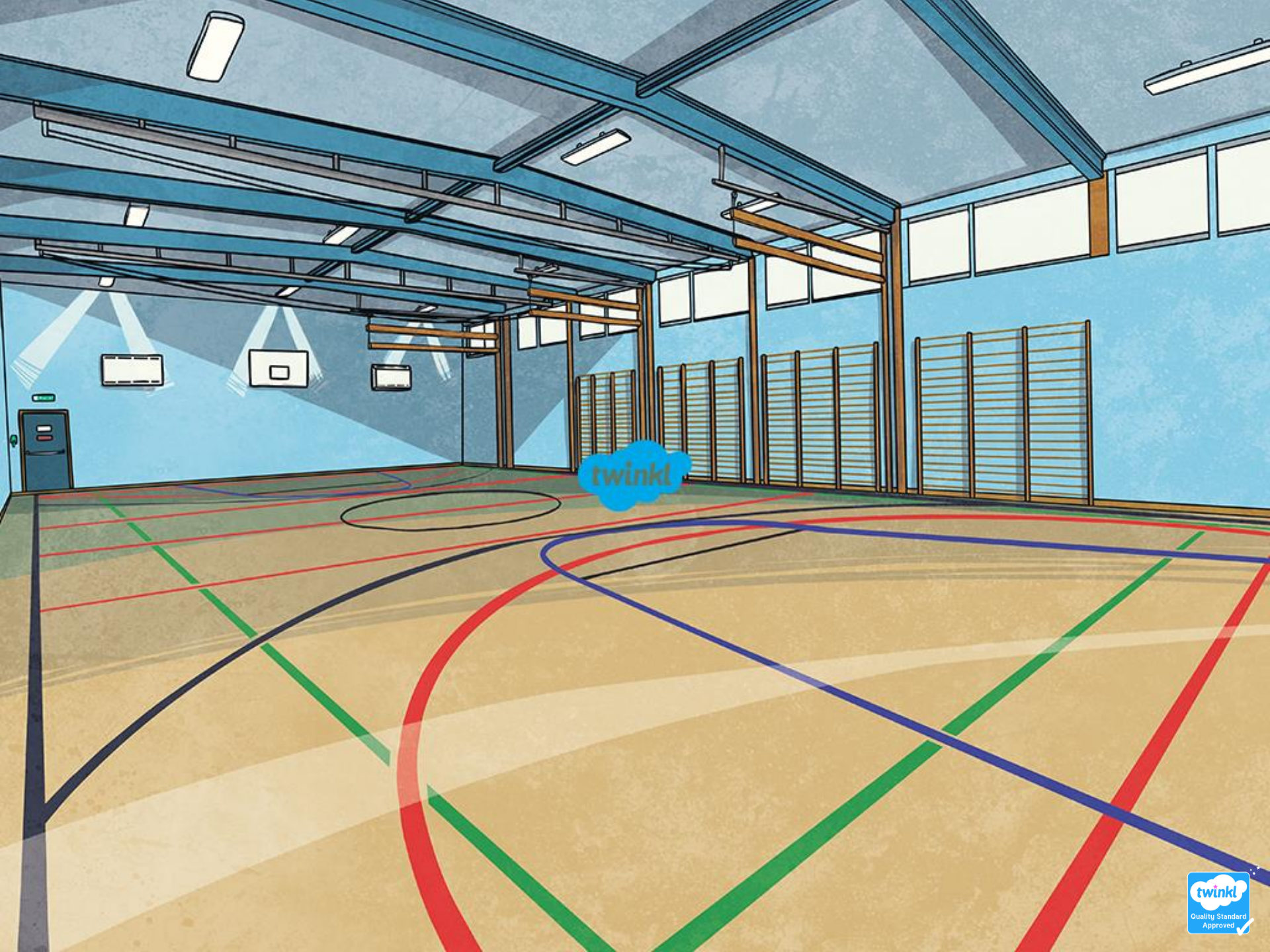
twinkl
twinkl
Quality Standard
Approved